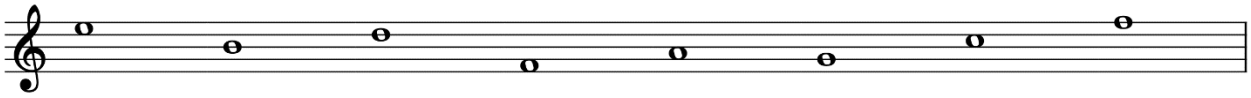

Write the letter name of each note.

_____ _____ _____ _____ _____ _____ _____ _____

Circle the pair of notes that travel UP.

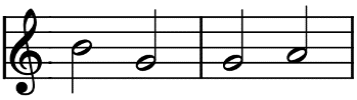

Circle the pair of notes that travel DOWN.

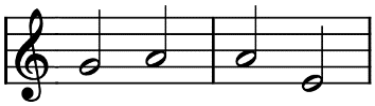

Circle the step.

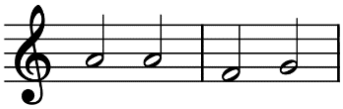

Circle the pair of notes that REPEAT.

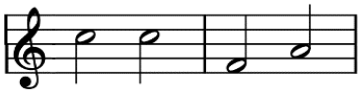

Circle the skip.

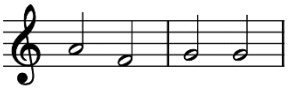

Name the following parts of the violin.

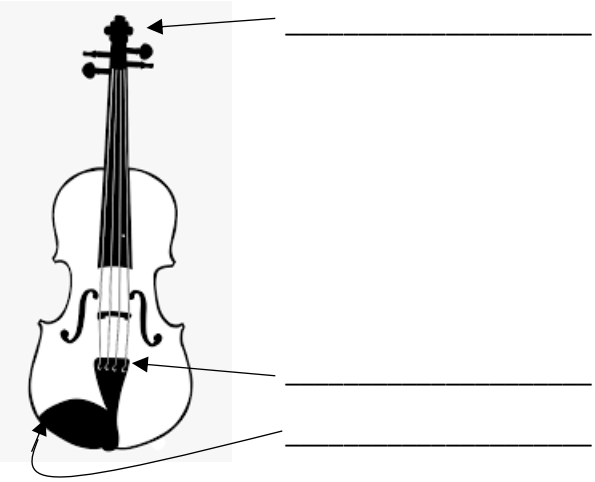

_____

_____

_____

Name the 4 strings on the violin.

_____ _____ _____ _____

Which is the lowest string on the violin?

_____

Match the note to its name.

_____ 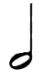

_____ 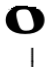

_____ 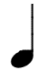

_____ 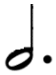

A. Whole Note
B. Dotted Half Note
C. Half Note
D. Quarter Note

Which type of note receives 2 counts?

_____

Write the letter name of the correct answer in the blank.

_____ Treble Clef

_____ Quarter Rest

_____ Forte

_____ Repeat Sign

_____ Time Signature

_____ Quiet

A. 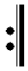

B. 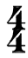

C. 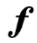

D. 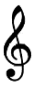

E. 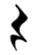

F.

Students should also be able to identify the following parts of a violin:

Scroll

Neck

Bridge

Tailpiece

Chinrest